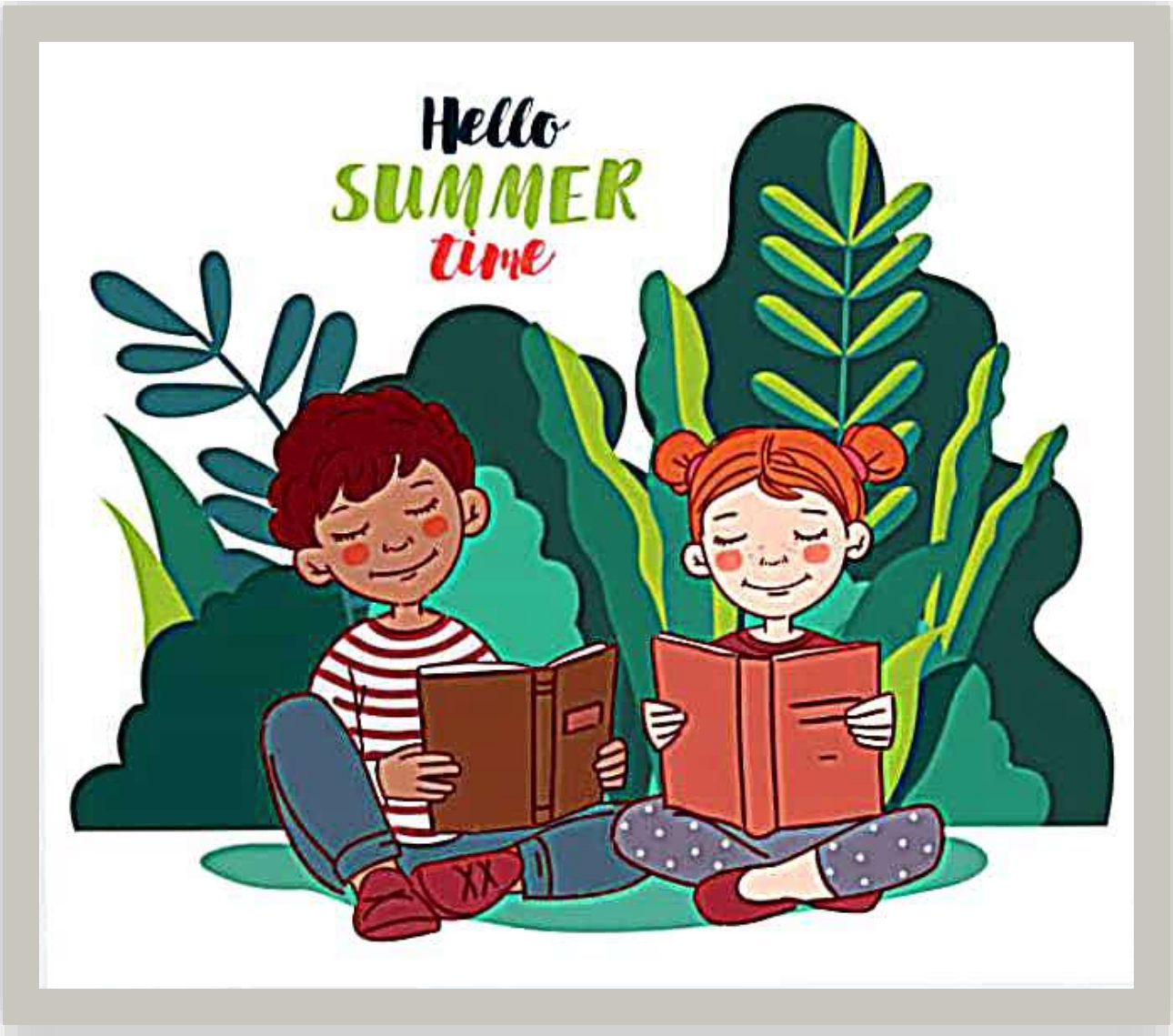

J.V.M.SR.SEC. SCHOOL

CLASS – VII

HOLIDAY'S HOME WORK

SESSION 2022-23

STUDENT'S NAME- .....

ROLL NO- .....

DEAR PARENTS,

Holidays are the time when we can connect with child in many ways. As you are your child's first teacher, you can encourage your child's love for learning by participating in many activities at home. Working together will help your child build confidence, learn to reason and develop skills necessary for his/her education.

Take your Child for morning yoga, talk about the things that you see around.

Play indoor games with your child.

Let your child help around house doing small jobs like cleaning, watering plants etc.

To spend quality time with your child.

Encourage them to spend time with grandparents.

Communication will play pivotal role in grooming the overall personality of the children. Converse your child preferably in English.

GENERAL INSTRUCTIONS TO BE FOLLOWED WHILE DOING HOLIDAYS HOMEWORK:

Do the work according to the roll numbers.

Holidays home work should be done as per the instructions given on A4, A3 size sheets or charts.

The child should be assessed for the neat handwriting, presentation, creativity.

Parents can be facilitator at home but the work should be done independently by the child in his/ her own handwriting.

Thank you

ENGLISH

*Attempt the following worksheets:

Irregular Plural Nouns

T	O	V	A	A	S	G	A	I	C	A	I	O	S
G	E	N	E	R	A	Y	C	I	E	L	C	U	N
O	R	S	M	A	P	P	E	N	D	I	C	E	S
I	N	Y	M	B	M	E	M	O	R	A	N	D	A
N	I	L	A	T	A	S	E	V	O	O	H	I	T
D	S	L	T	I	A	C	E	A	A	D	A	C	O
I	T	A	R	A	N	B	T	T	R	A	S	O	L
C	I	B	I	S	E	D	A	E	C	I	E	R	T
E	M	I	C	E	M	D	A	H	R	S	A	P	I
S	U	O	E	E	O	M	T	M	L	I	M	O	I
S	L	C	S	U	N	H	D	E	N	E	A	R	E
E	I	H	T	H	E	I	N	D	A	S	T	A	P
S	E	A	P	R	H	C	M	I	O	S	S	R	O
H	D	U	P	C	P	L	D	A	I	A	L	C	C

DATA
BACTERIA
CORPORA
OVA
SYLLABI
MEDIA
GENERA
APPENDICES
MEMORANDA
MATRICES
PHENOMENA
INDICES
STIMULI
NUCLEI
HOOVES

Play this puzzle online at : https://thewordsearch.com/puzzle/634914/

Types of Sentences

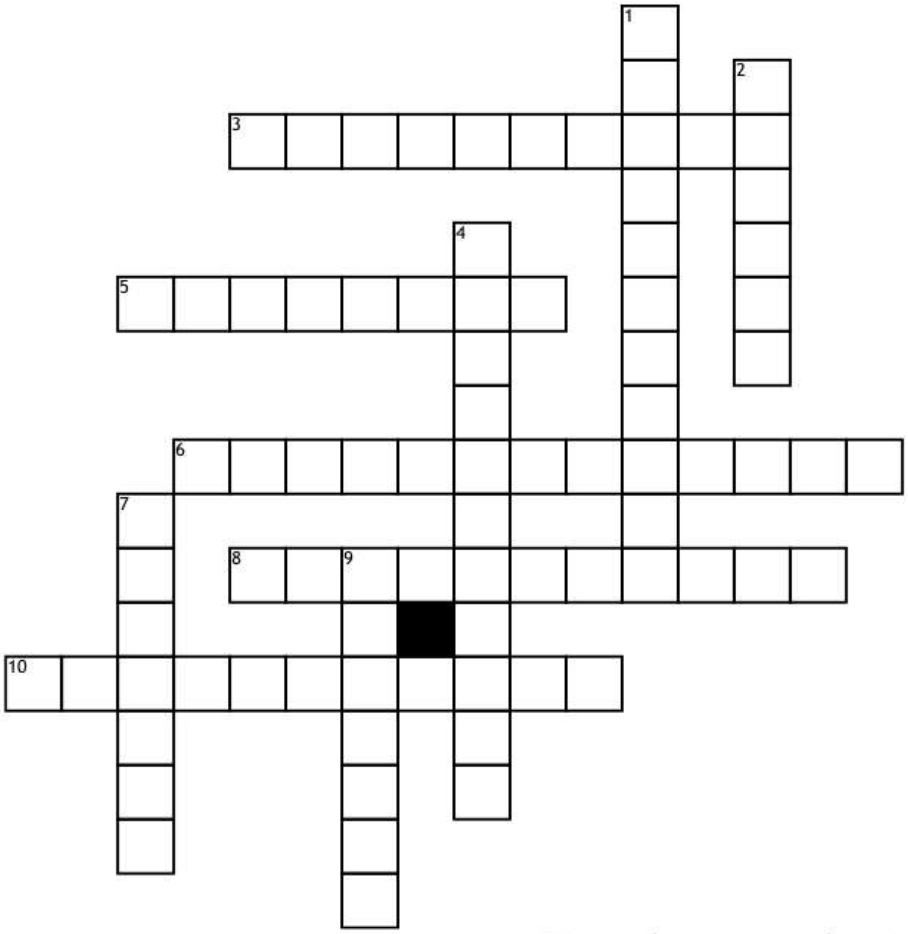

Across

3. Kind of sentence that ends in either an exclamation mark or a period.

5. Exclamatory sentences are used to express strong _____.

6. Type of sentence that asks questions.

8. Type of sentence that can only be ended with an exclamation mark.

10. Type of sentence that is most commonly used.

Down

1. Antonym of imperative.

2. Punctuation that a declarative sentence ends in.

4. Declarative sentences are used to share _____.

7. Synonym of important.

9. These sentences are sometimes considered _____.

Collective and abstract noun

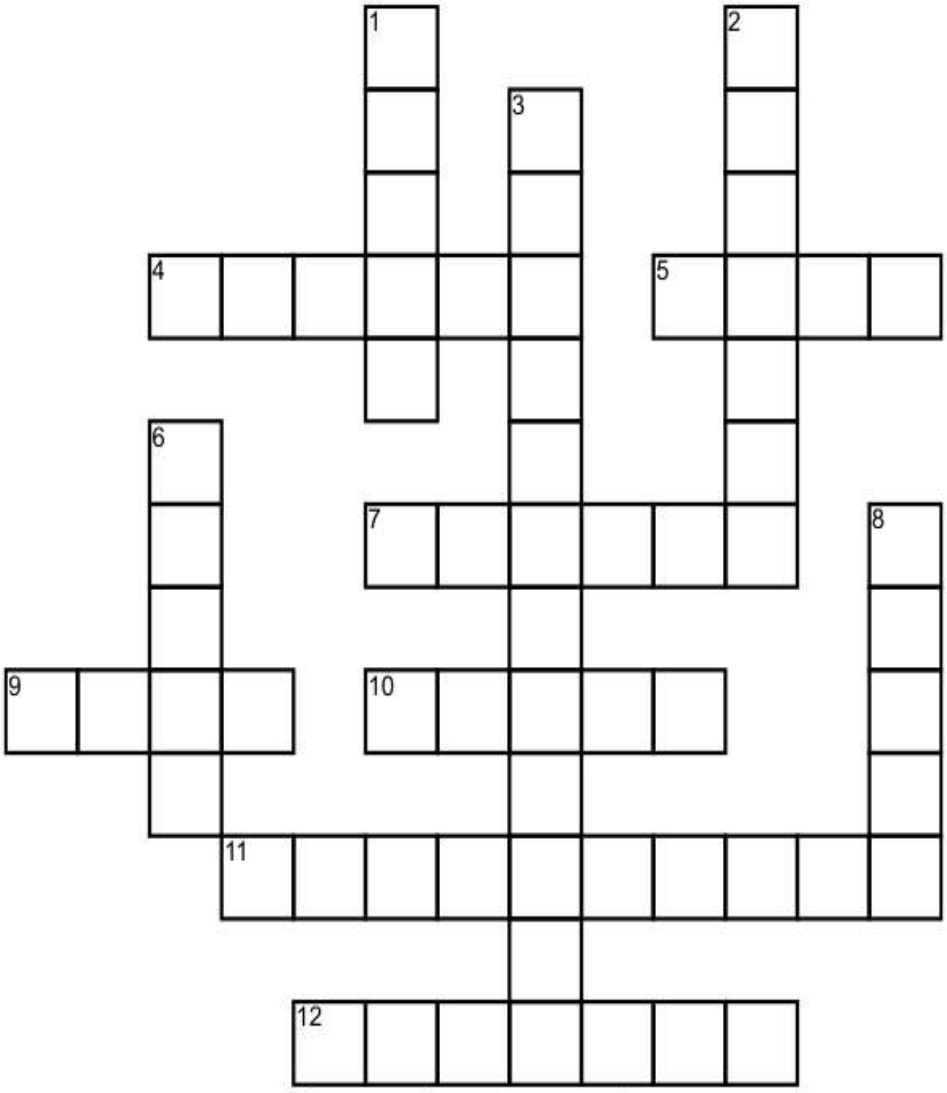

Across

4. a group of stairs

5. a felling of extreme dislike

7. a group of crows

9. group of cattle

10. a emotion felt when very angry

11. A quality shared among friends

12. a quality possessed by those who are honest

Down

1. a group of mountains

2. a quality possessed by those who are royal

3. a quality possessed by intelligent people

6. a group of bees

8. a group of reed

Practice

A Fill in the blanks with **a**, **an** or **the** appropriately.

1. Manish bought _____ doll for his sister. _____ doll was _____ gift for her birthday. She liked _____ gift very much.
2. She bought _____ ice cream and gave _____ ice-cream to her little brother.
3. My grandma brought _____ umbrella and _____ hat from Singapore. She gave me _____ hat, and gave _____ umbrella to my sister.
4. I saw _____ little boy run across. _____ car hit _____ boy. _____ car stopped and _____ man came out of _____ car. _____ man phoned for _____ ambulance immediately. _____ ambulance arrived in no time.
5. _____ old man and _____ little girl entered _____ hotel. _____ old man ordered _____ cup of tea for himself and _____ ice cream for _____ little girl.

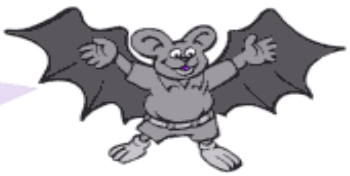

*We use **the** before any noun when it is a particular one. The listener knows which one we are talking about.*

I lost **the** pen which father gave me yesterday. (That particular pen father gave yesterday, not any other.)

Where is **the** boy wearing a blue sweater? (not any other boy)
I want to see **the** letter Monica sent you. (not any other letter)

(A) Revise chapter -1 to 4 in literature and do written practice of all exercises of Noun, Sentence and Article.

(B) Do the following activities according to your roll number.

(Literature)

*** Make a beautiful sketch of Shashi Deshpande on a chart paper writing about her achievements and decorate it with beautiful colours. (1-20)**

*** Make a beautiful dictionary choosing the difficult words from your literature book (ch-1 to 5) and also write their synonyms and antonyms. (21-40)**

(Grammar)

*** Make an attractive 3D model of noun with waste material and describe its all kinds with examples. (1-12)**

*** Make an Article project in which you will mention its uses and kinds with examples. (13-24)**

*** Make a beautiful chart on the topic of sentence and decorate it with beautiful colours.(25-36)**

(C) Write one page of English writing daily in a separate notebook.

PAGE

2022-23
ग्रीष्मावकाश गृहकार्य
सातवीं
हिन्दी

पाठ्य-पुस्तक →
वसंत भाग-2 → पाठ- 1 (हम पंछी उन्मुक्त गगन के)
पाठ-2 (दादी माँ)
पाठ्य-पुस्तक के पाठ-1 व 2 के शब्दार्थ एवं प्रश्न-उत्तर का लिखित एवं मौखिक अभ्यास कीजिए।

कार्यपत्रिका → (हम पंछी उन्मुक्त गगन के)

प्रश्न-1) पक्षी कहाँ उड़ना पसंद करते हैं?

प्रश्न-2) पक्षी क्या खाना चाहते हैं?

प्रश्न-3) प्रस्तुत कविता के कवि का क्या नाम है?

प्रश्न-4) पक्षी कहाँ बन्द रहना पसंद नहीं करते हैं?

प्रश्न-5) कविता में क्षितिज तक कौन जाना चाहते हैं?

रिक्त स्थानों की पूर्ति कीजिए-

प्रश्न-6) कनक का अर्थ _____ होता है।

7) _____ से टकराकर पक्षियों के पंख टूट जाएंगे।

8. पक्षी नदी का बहता _____ पीना चाहते हैं।

9. पंख _____ के लिए दिए हैं।

10. उन्मुक्त का अर्थ _____ आकाश है।

DATE
PAGE

कार्यपत्रिका → (दादी माँ)

प्रश्न-1) किसकी मृत्यु के बाद घर की आर्थिक स्थिति खराब हो गई?
उत्तर -

प्रश्न-2) पुस्तक के पाठ दादी माँ में किस देशी महीने की बात की गई है?
उत्तर -

प्रश्न-3) बीमार होने पर लेखक की सबसे अधिक देखभाल कौन करता था?
उत्तर -

प्रश्न-4) बीमार होने पर कौन-सी दाल की खिचड़ी खानी चाहिए?
उत्तर -

प्रश्न-5) दादी घर में किसी के बीमार पड़ने पर सबसे अधिक ध्यान किस बात का रखती थी?
उत्तर -

रिक्त स्थानों की पूर्ति कीजिए -

6. लेखक के बड़े भाई का नाम _____ है।

7. यह संस्मरण (पाठ) _____ की याद में लिखा गया है।

8. दादी का स्वभाव _____ था।

9. रामू की चाची ने दादी से _____ उधार लिए थे।

10. कहानी में लेखक की _____ कमजोरी का वर्णन है।

पाठ्य-पुस्तक से संबंधित क्रियाकलाप -

1. आकाश में उड़ान भरते हुए पक्षी का चित्र बनाइए।
2. पिंजरे का अनुपयोगी चीजों के माध्यम से मॉडल तैयार कीजिए।
3. विभिन्न प्रकार के पक्षियों के चित्र स्क्रैप बुक में लगाइए।

DATE
PAGE

4. पूरे परिवार की किसी उत्सव या त्योहार में एक साथ ली गई फोटो को स्क्रैप बुक में फ्रेम बनाकर लगाइए।
5. अपनी दादी या नानी से संबंधित कुछ पंक्तियाँ कहानी के रूप में लिखिए।

नोट→ उपर्युक्त में से कोई भी तीन क्रियाकलाप कीजिए।

अन्य क्रियाकलाप (रचनात्मक अभिव्यक्ति के लिए)

1. व्याकरण के पाठ-1 व 2 के प्रश्न-उत्तर का अभ्यास पुस्तिका में अभ्यास करें।
2. महाभारत के पाठ-1 से 3 के प्रश्न-उत्तर का अभ्यास करें।
3. स्क्रैप बुक में किन्हीं आठ देशी महीनों के नाम रंगीन पेन से लिखें।
4. सफेद चार्ट पर किसी भी आकार में काले रंग का चार्ट चिपकाकर उस पर विलोम शब्द लिखें।
5. महाभारत में दिए गए पात्रों में से पाँचों पाण्डवों के बारे में अपने विचार व्यक्त करते हुए कुछ वाक्य लिखिए
6. अपने बचपन की किसी घटना को कहानी के माध्यम से प्रस्तुत करते हुए लिखिए।
7. भारतीय संविधान द्वारा मान्यता प्राप्त बाईस (22) भाषाओं को चार्ट पर अलग-अलग रंग के (गोल पेपर काटकर) आकार वाले पेपर पर लिखिए व उन्हें चिपकाइए।
8. प्रतिदिन एक नया विचार (Thought) खोजकर स्क्रैप बुक में लिखिए।

MATHS

*** Revise Ch-1,2 and 3 in separate Maths revision Notebook (DO WRITTEN PRACTICE).**

***Do Lab Activities (1 to 5) in Maths Lab Station.**

ART INTEGRATED ACTIVITIES (DO ANY TWO)

1) ON A3 Size sheet show the properties of integers in a tabular form.

2) Make a beautiful peacock or any bird using the concept of fractions on card board.

3) Draw various shapes such as square, rectangle, triangle, pentagon or any shape of your choice on chart paper and show different fractions.

4) Make a flow chart showing the rules of integers.

5) Show different decimal numbers on a graph paper.

A) Six tenths. B) twenty-four hundredths

C) fourteen tenths. D) Sixty-four hundredths

ASSIGNMENT QUESTIONS

Q1. Which one is greater : (9) +(-5) - (-6) or (-8) +15 + (-5) ?

Q2. In a class test, (+4) are given for every correct answer and (-2) marks are given for every incorrect answer. Rohan answered 7 correct questions and 3 incorrect questions. What is his total score?

Q3.The temperature at a place rises from. -15°C to 25°C. What is the rise in temperature ?

Q 4 Write a pair of negative integer and a positive integer whose difference is (–5) .

Q5. The length of rectangular garden is 7/8 m and breadth 5/3 m. What is the perimeter of rectangular garden ?

Q6 Convert 985 mm into cm, m and km.

Q7. The value of 4 x 0.4 X 0.04X 0.004= ..... .

Q8. There are 80 students in a class. 2/5 students like to study English and 1/2 of the students like to study Maths and remaining students like to study Science.

A) Find the number of students who like to study English and Maths.

B) Find the number of students who like to study Sciene.

Q9. A truck covers a distance of 37.8 km in 1.4 litres of petrol. How much distance will it cover in 1 litre of petrol ?

Q10. Find the mean, mode and median of the given data

42,56,73,85,91,15,42,58,43,25 .

SCIENCE

- **Do the following activities as per the given instructions:**
- **Do the following questions of the given worksheet on A4 size lining sheet and make a file.**

*** Activities for (Roll no. 1-10)**

1. Grow the seeds of coriander. Write the observation of its growth. Also paste its picture.
2. Draw a well labeled diagram of human digestive system with its explanation on an A-3 size sheet.
3. Collect different types of fabric and paste them in your scrap book with its labeling.

- **Activities for (Roll no. 11-20)**

1. Make a structure of stomata by using kidney beans. How does the stomata contribute to photosynthesis and transpiration?
2. Make an assignment on tooth decay. Mention its causes, treatment and precautions
3. Write the uses of different fabrics in daily life.

- **Activities for (Roll no. 21-30)**

4. Take two slices of bread in your home. Keep one slice in refrigerator and other outside at room temperature with water sprinkled on it. Note the observations.
5. Fast food is not good for health. Compose a story with a above message where in a girl explains to her younger brother, the bad effects of eating bad foods.
6. Collect the information about the animals from which fibres like silk, wool etc are obtained.

- A**ctivities for (Roll no. 31 onwards)**

1. Draw a well labeled diagram of photosynthesis on A-4 size sheet. Explain the process and its essential components.
2. Find out the names of food items of various states of our country and mark them on the map of India. Is their any relation between the food habits and the climatic and geographical location of that place? comment.
3. Make a colourful and labelled chart on the life history of silk moths.

- **Revise lesson 1, 2 , 3&4**

WORKSHEET

1. What is a symbiotic relationship? Explain with examples.

2. Give reason – Mushrooms are called saprophytes.

3. Why are insectivorous plants called partially heterotrophs?

4. Why do legumes have root nodules?
5. Define the terms:- a) Autotrophic Nutrition b) Heterotrophic Nutrition
6. Why do leaves of a plant kept in dark become yellow?
7. What are ruminants? How is food digested in ruminants?
8. Write function of bile. Where it is stored?
9. We cannot digest cellulose. Why?
10. Write the functions of Tongue.
11. Match the Columns

Column A	**Column B**
1. Proteins	a) Fatty acid and glycerol
2. fats	b) simple sugar
3. carbohydrates	c) amino acid
4. salivary amylase	d) liver
5. bile	e) buccal cavity

12. Explain the steps involved in the production of wool.
13. Describe the life cycle of a silk moth.
14. What is sorter's disease?
15. Describe the occupational hazards in the silk industry.

Social Science

Dear students do the following activities according to your roll number.

Activities	Roll No 1 to 12	Roll No 13 to 24	Roll No 24 onward
Geography	Make a model on 'Environment Day' or 'Save Environment'.	Make a Model on 'Interior Of the Earth'	Make a model of 'Rock cycle'.
Civics	Collect information about 'Midday meal scheme' and prepare a pictorial project on it.	Government of India had introduced 'Ayushman Bharat Yojana' for the health welfare for people of India.Through a project show, how it is useful for them .	Through a pictorial project do comparison on facilities of Public Healthcare And Private Healthcare.
History	On a political map of India mark famous dynasties during Mediaeval period and find out a) founder of the Dynasty. b) area under their control. c)famous ruler of the dynasty. **Note** :- **Do in scrap file**.	During Medieval period famous temples were built. On a political map of India mark at least five such temples and find out a) location of the temple. b) architectural style of the temple. c) the deity to whom the temple is dedicated. **Note** :- **Do in scrap file**.	On a political map of India mark the prominent monuments made during the Delhi Sultanate and find out a) name the location of the monument. b) purpose of building that monument. C) present condition of the monument with its photographs. **Note :- Do in scrap file.**

2).Do the following worksheet in S.St. Notebook.

1. Where are manuscripts preserved?

2. Who were the writers of early medieval India?

3. What is the difference between natural environment and human environment?

4. How do human activities in the modern world causes imbalance in the natural environment?

5. Give examples of sedimentary, Metamorphic and igneous rocks.

6. What happens to rocks that are exposed to Intense heat and pressure?

7. Define social equality. Give example of social equality from your surroundings.

8. Who was Rosa parks and what did she do?

9. Do women face discrimination in terms of Healthcare? Give one example.

10. Is adequate Health Care available to all? If not why?

3)learn and write question answer of Chapter 1,2 of Geography, History and Civics in practice notebook.

DRAWING

Dear Students

Do book pages

no. 78,79,80,81,100

in Drawing notebook fill with beautiful colours ....

Computer

1. **Learn Lesson 1,2 full.**
2. **Do the activity according to Roll Number.**

- **Roll No. (1 To 5) Create a chart of different number system.**
- **Roll No.(5-10) Create a worksheet to maintain your monthly expenses on Stationery.**
- **Roll No.(11-15) Create a document on ‘ Uses of Google Apps’ using**

Google Drive.

- **Roll No.(15-20) Create a Power Point Presentation on the topic ‘Number System’**
- **Roll No. (21 – till last) Create a chart of different mainly used Google Apps**

G.K.

(A).Revise chapter- 1-12 .

(B) *Use waste material to prepare models and charts.

***Do the following activities according to your roll number.**

1. Make a model showing proper disposal of waste. (1-10)

2. Make a chart showing the achievements of sportspersons who have physically disabilities.(11-20)

3. Make a chart on Olympic medalists of India. (21-30)

4. Make a model showing the ways to save the environment.(31-40)

Attempt the following worksheets :

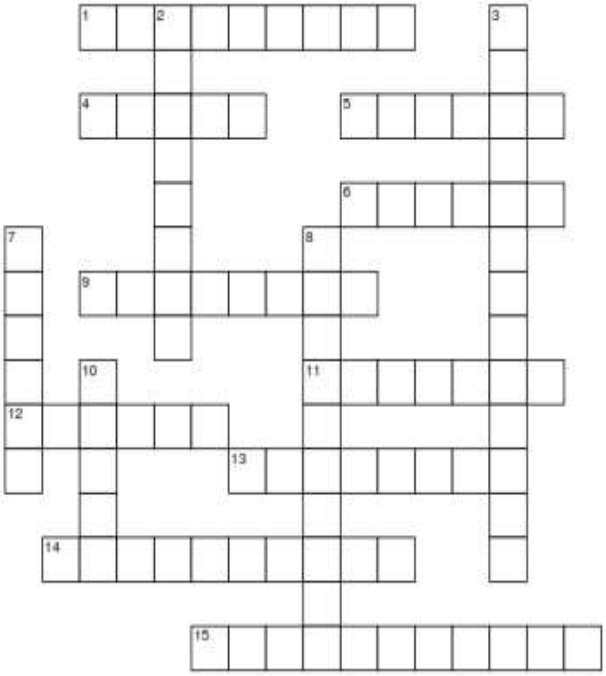

ACROSS

1 Canberra is the capital of which country?
4 Beijing is the capital of which country?
5 Brasilia is the capital of which country?
6 Stockholm is the capital of which country?
9 Islamabad is the capital of which country?
11 Berlin is the capital of which country?
12 Ottawa is the capital of which country?
13 Bangkok is the capital of which country?
14 Dhaka is the capital of which country?
15 Kabul is the capital of which country?

DOWN

2 Colombo is the capital of which country?
3 London is the capital of which country?
7 Paris is the capital of which country?
8 Dhaka is the capital of which country?
10 New Delhi is the capital of which country?

Write **True** if the statement is **correct**. **False** if the statement is **incorrect:**

1. The dragon represents **wisdom, power and wealth.** _____

2. **The lion** symbolizes **power, wisdom, and superiority.** _____

3. **Sumba and Yoga** is part of Chinese festival ? _____

4. **The offering of food** serves to bring ancestors and other beings in the

   Other world closer to oneself. _____

5. **Chinese New Year** is the festival that celebrates **Spring Festival.** _____

6. **Lantern display and lucky charms are part of the festival.** _____

7. **Firework display expresses sadness among the people.** _____

8. **Chinese New Year is being celebrated by the whole world.**_____

9. **Chinese celebrates the festival during Summer Time.** _____

10. **Chinese calendar is based on animal symbols.** _____

1. Fill in the blanks :-

i. The longest bone .....

ii. The smallest bone .....

iii. The strongest bone .....

iv. Largest organ in the body .....

v. What has hands but cannot clap .....

vi. I have a ring but no fingers .....

[Help Box :- Chin bone, Skin, Stapes (in the middle ear), Femur (thigh bones) telephone, Clock]

2. Match the column :-

i. The highest waterfall in India	Cow
ii. The highest mountain in India	Mother Teresa
iii. Largest ocean island. (1,536 square Kilometer area in India)	Rabindranath Tagore
iv. Nobel Prize for Literature (1913)	Jog Falls
v. Nobel prize for Peace (1979)	Kanchenjunga
vi. It has sweat glands in its nose	Middle Andaman.

(2022-23)

ग्रीष्मावकाश गृहकार्य
सातवीं
संस्कृत

संस्कृत वैदिका
पाठ्य पुस्तक
पाठ 1 → (वन्दना)
पाठ 2 → (वार्तालापः)
पाठ 3 → (मूर्खाणाम् उपदेशः प्रकोपाय)

पाठ्यपुस्तक के पाठ 1, 2 व 3 के शब्दार्थ एवं प्रश्न-उत्तर का लिखित एवं मौखिक अभ्यास कीजिए।

(कार्यपत्रिका) → (वन्दना, वार्तालापः)

प्रश्न 1. सरस्वती कीदृशं हारं धारयति ?

प्रश्न 2. सरस्वत्याः हस्ते किम् अस्ति ?

प्रश्न 3. आरवः श्वः कुत्र गमिष्यति ?

प्रश्न 4. सरोजनीनगरे कस्य मातुलस्य गृहम् अस्ति ?

प्रश्न 5. का क्रोत्स्यति ?

निम्नलिखित रिक्त स्थानों की पूर्ति करें।

प्रश्न 1. सिंहः जलं _____ । (पिब्)

प्रश्न 2. आवाम् त्वां _____ । (नम्)

प्रश्न 3. वानराः _____ । (क्रुध्)

प्रश्न 4. _____ अतिशीतः अभवत् ।

प्रश्न 5. _____ वानराः सन्ति ।

* बहुविकल्पीय प्रश्नों के उत्तर दे।

प्रश्न 1. जनाः आपणं किम् आनेतुम् गच्छति ?
विद्या ☐ धनम् ☐ वस्तूनि ☐

प्रश्न 2. छात्राः विद्यालये किम् प्राप्तुम् गच्छन्ति ?
धनम् ☐ विद्याम् ☐ वस्त्राणि ☐

(रचनात्मक अभिव्यक्ति के लिए) क्रियाकलाप)

(*) पाठ-1 वन्दना को चित्र सहित A-4 size शीट पर लिखो।

* वसंत पंचमी के दिन सरस्वती देवी की पूजा क्यों की जाती है? उसका क्या विधान है? इन सबकी जानकारी एकत्रित करके लिखिए।

* ज्ञान का महत्व दर्शाने वाला कोई संस्कृत श्लोक

DATE
PAGE

A-4 size sheet पर लिखें।

* हमारे जीवन में समय का बहुत महत्व है। समय का महत्व दर्शाने वाली पाँच संस्कृत पंक्तियां लिखिए।

* अपनी दिनचर्या पर आधारित एक सुन्दर चार्ट बनाइए

* मूर्खों को कभी भी सलाह नहीं देनी चाहिए इस कहानी को चित्र की सहायता से दर्शाते हुए एक चार्ट बनाए।

या

समय को दर्शाते हुए घड़ी का मॉडल बनाए।